Name : _____ Score : _____

Recognize the line of symmetry

Sheet 3

Is the dotted line on each shape a line of symmetry? Write yes or no.

1)

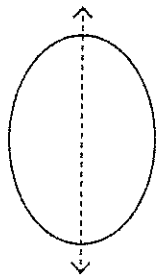

_____

2)

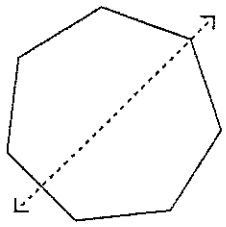

_____

3)

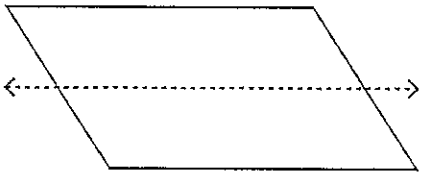

_____

4)

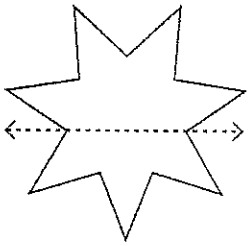

_____

5)

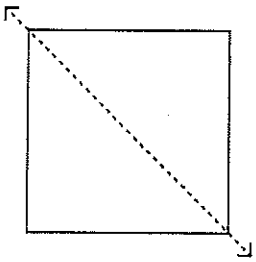

_____

6)

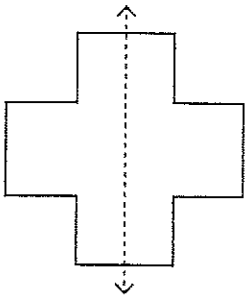

_____

7)

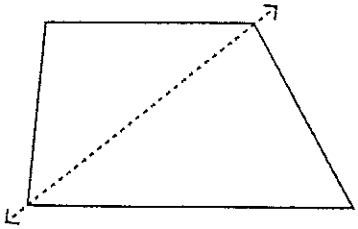

_____

8)

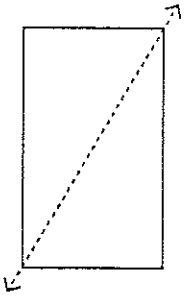

_____

Name : _____ Score : _____

Lines of Symmetry

Sheet 2

Draw lines of symmetry on each shape. Count and write the lines of symmetry you see.

1)

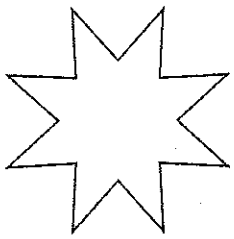

_____

2)

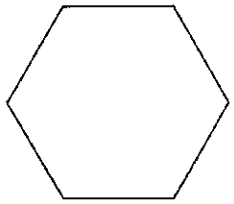

_____

3)

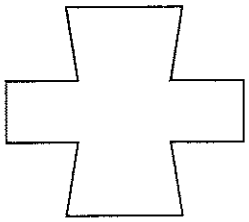

_____

4)

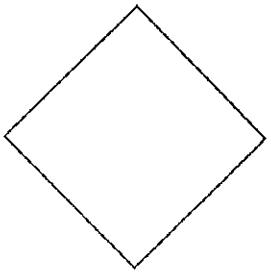

_____

5)

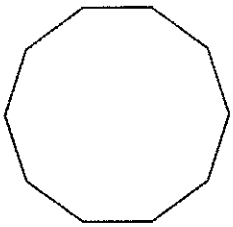

_____

6)

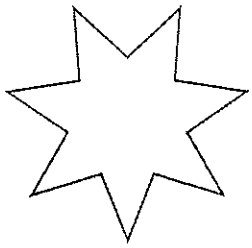

_____

7)

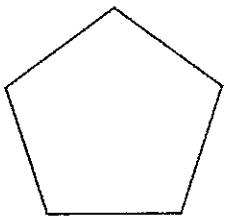

_____

8)

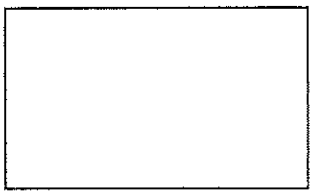

_____